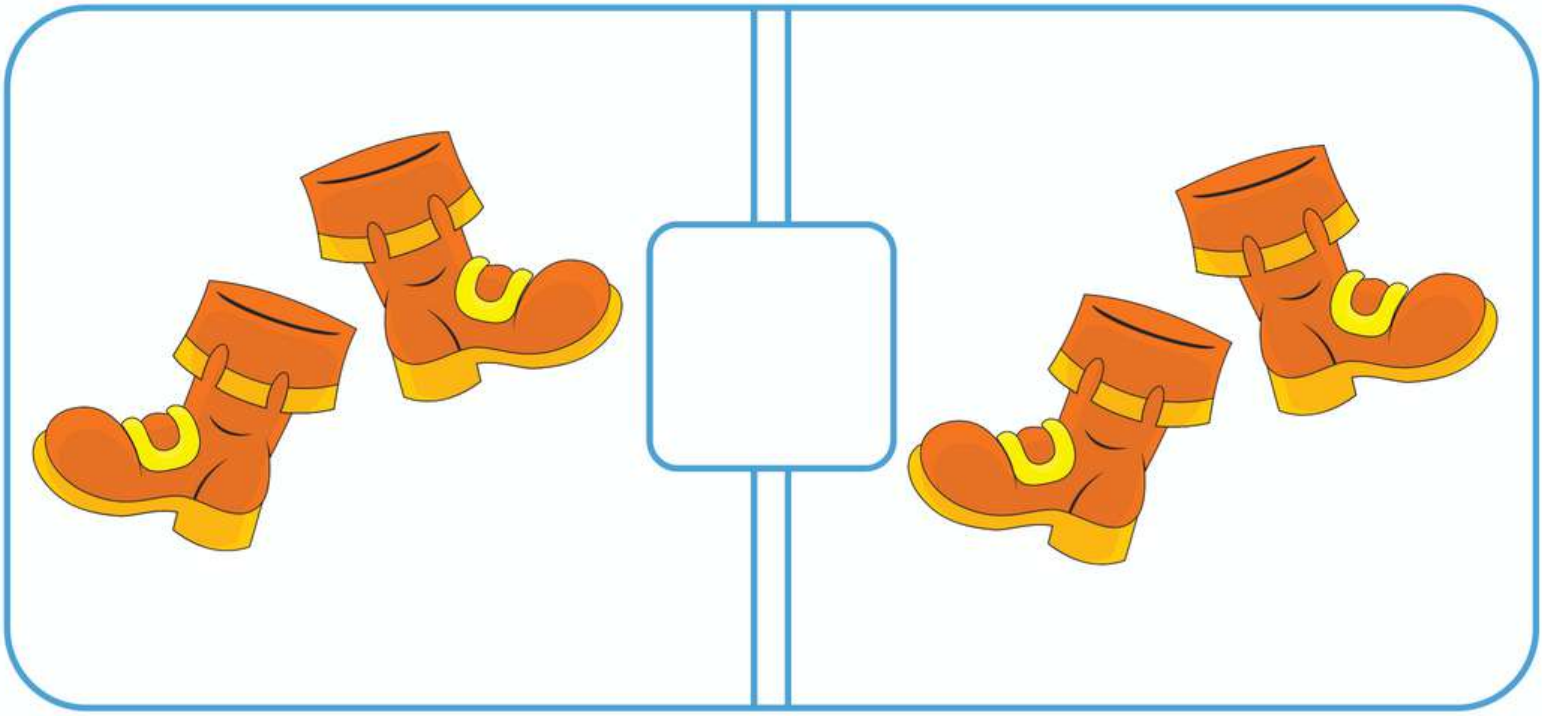

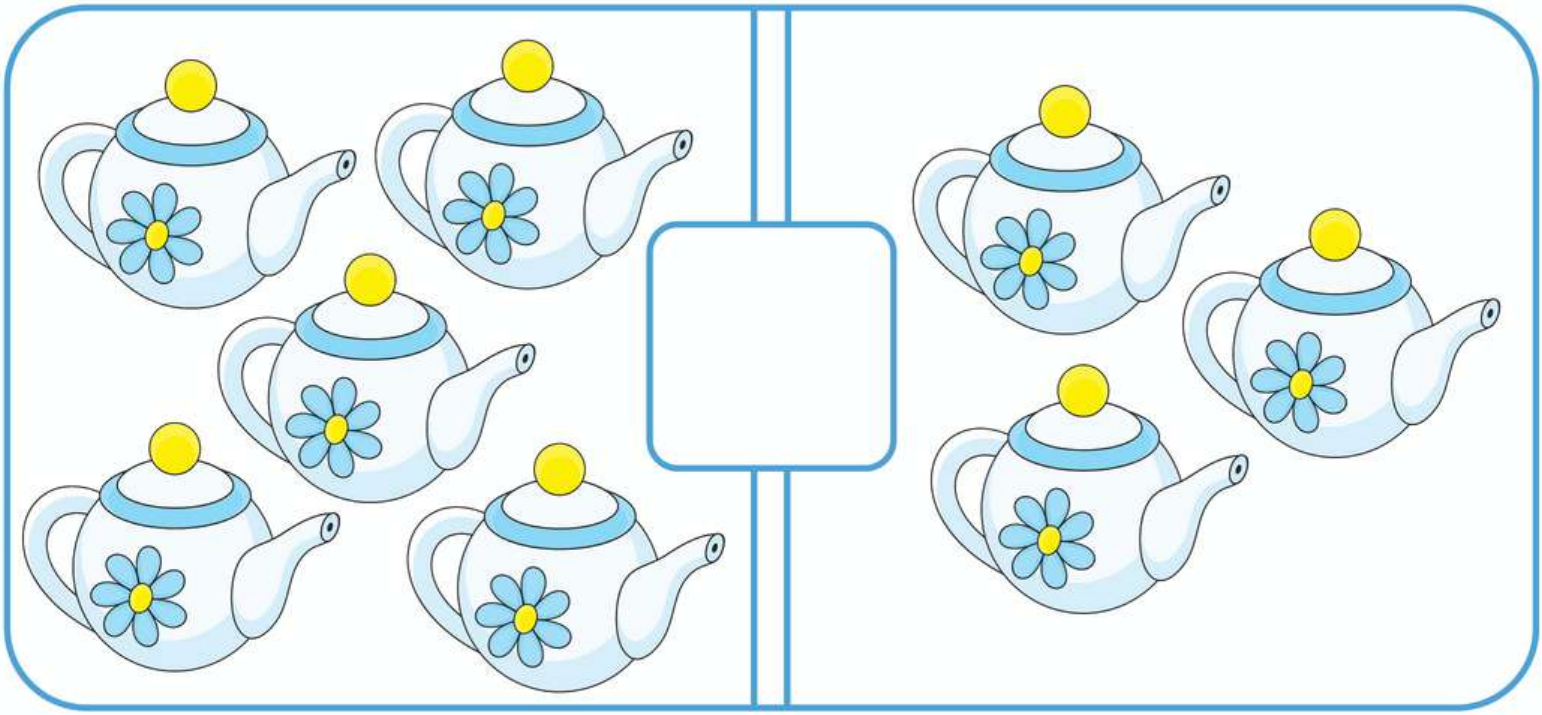

Wstaw znaki: >, < oraz =.

Kapitan Nauka

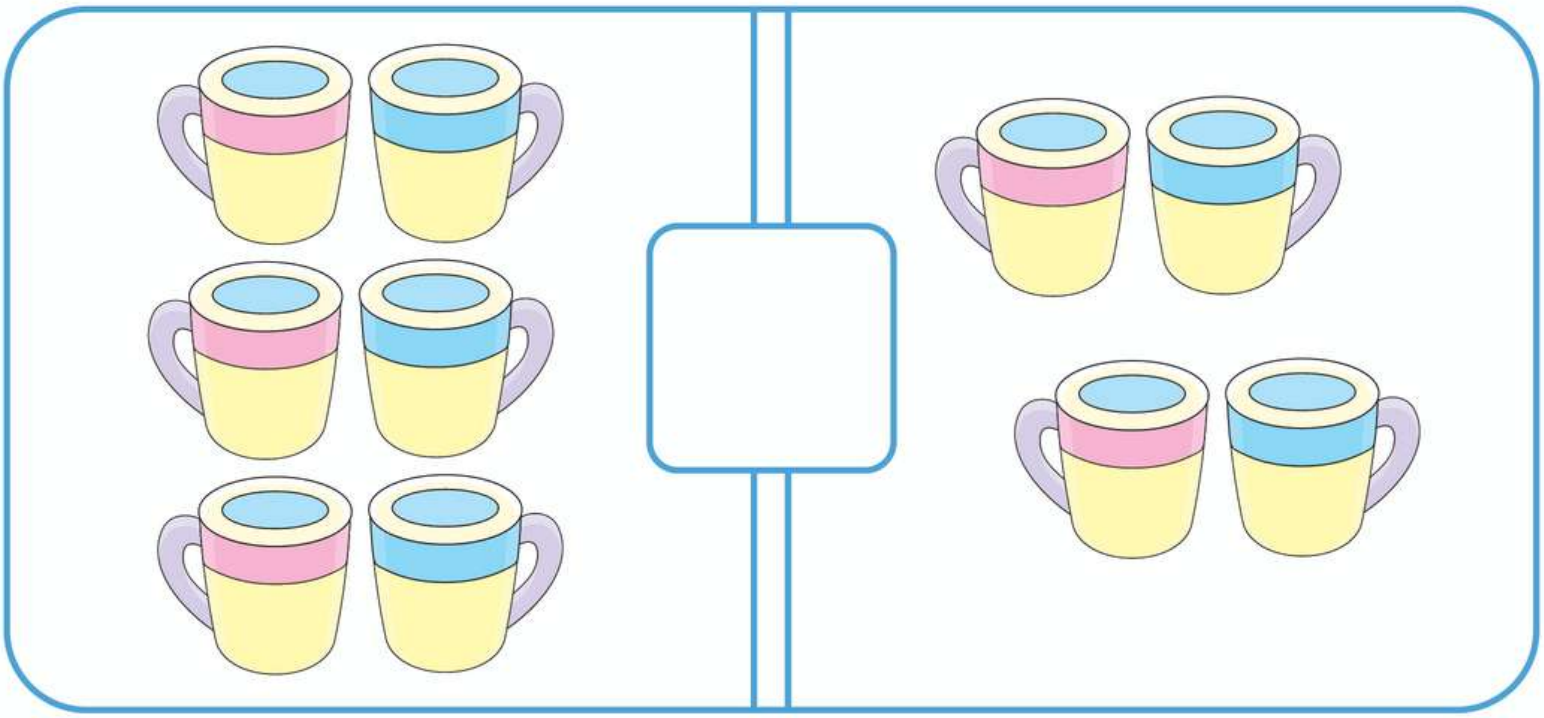

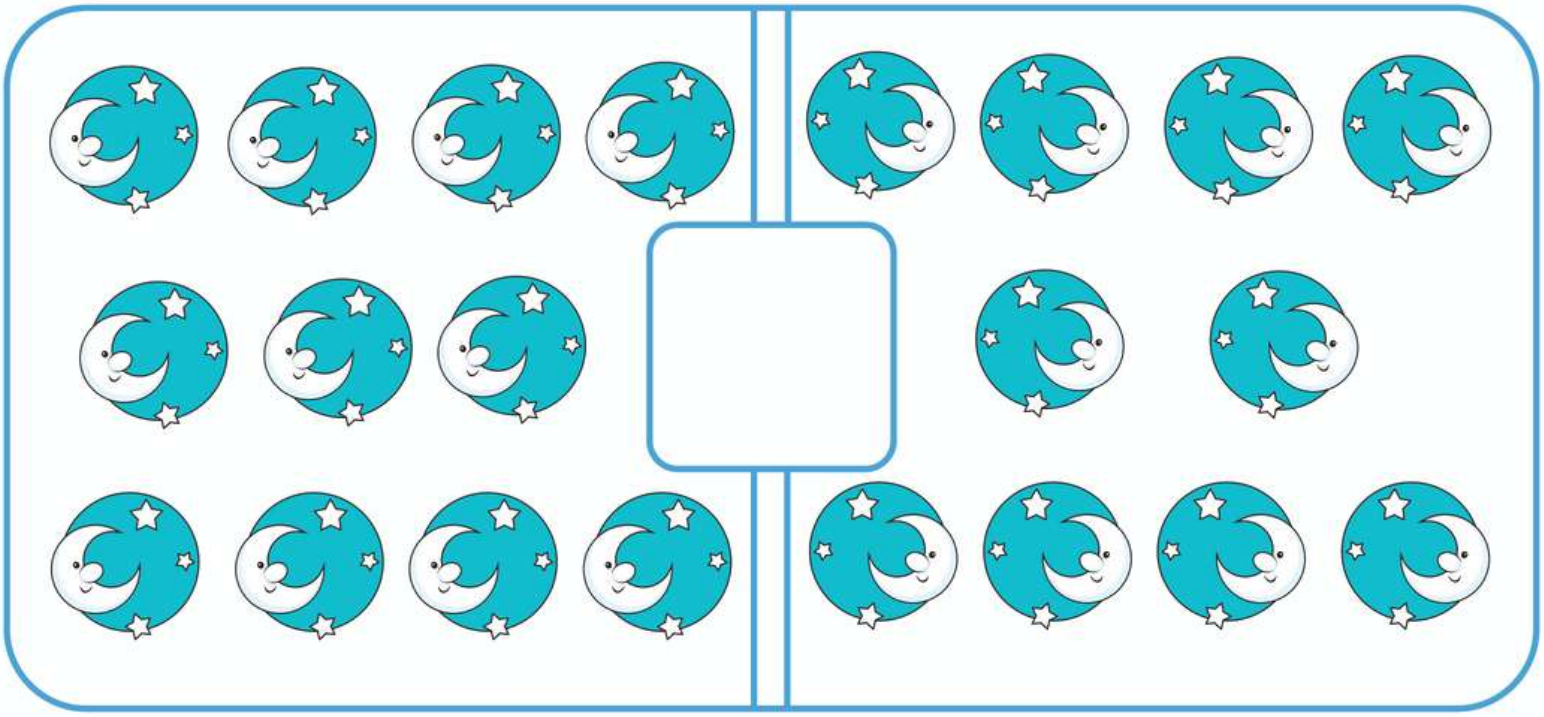

Wstaw znaki: >, < oraz =.

Kapitan Nauka

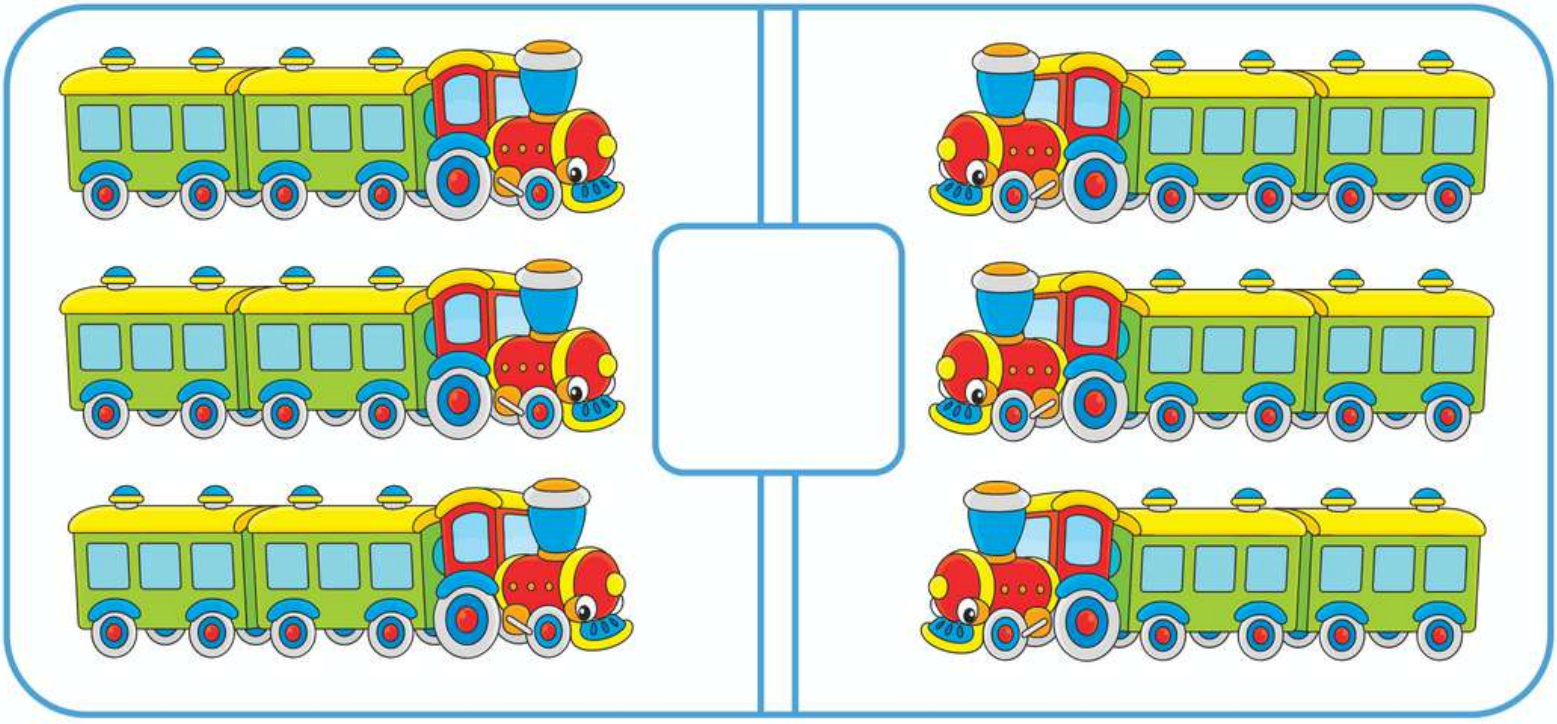

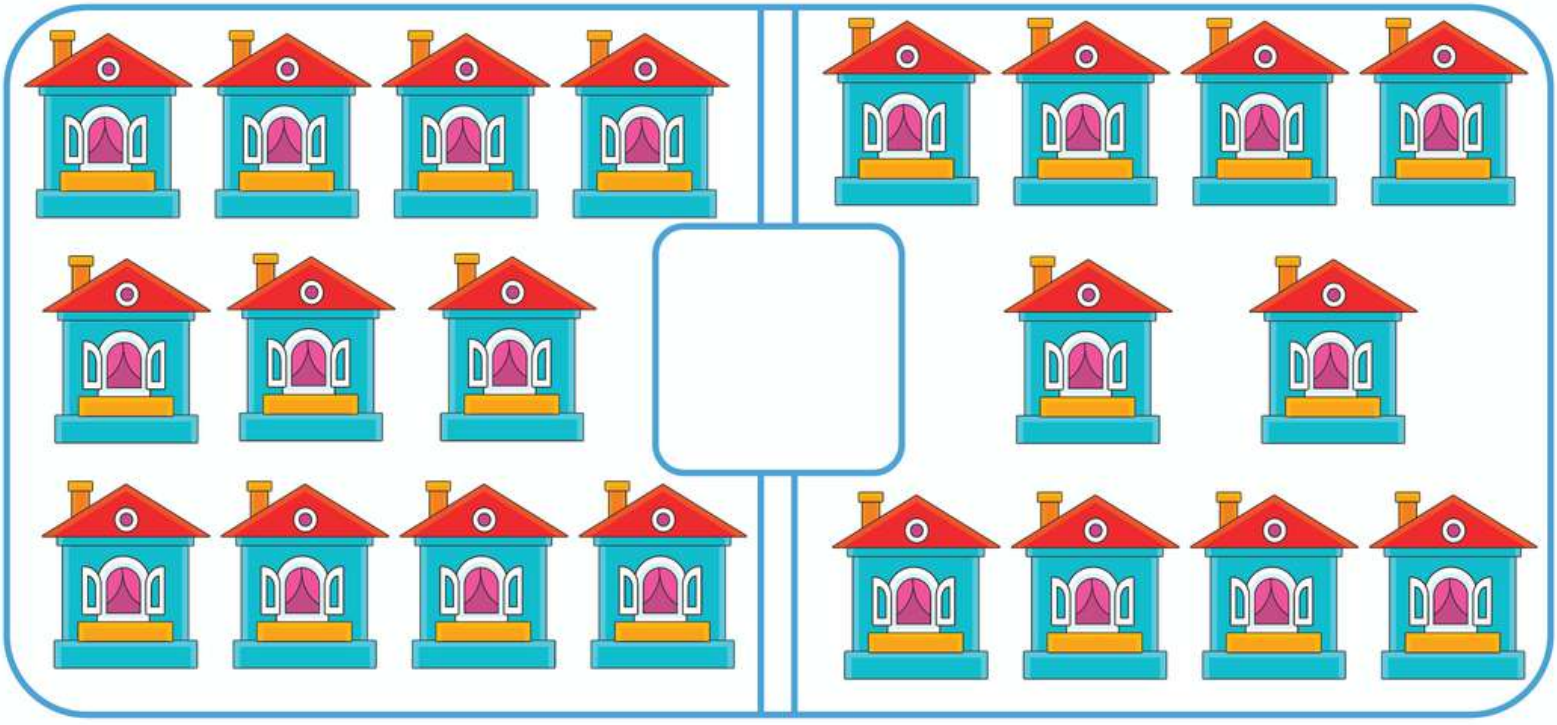

Wstaw znaki: >, < oraz =.

Kapitan Nauka

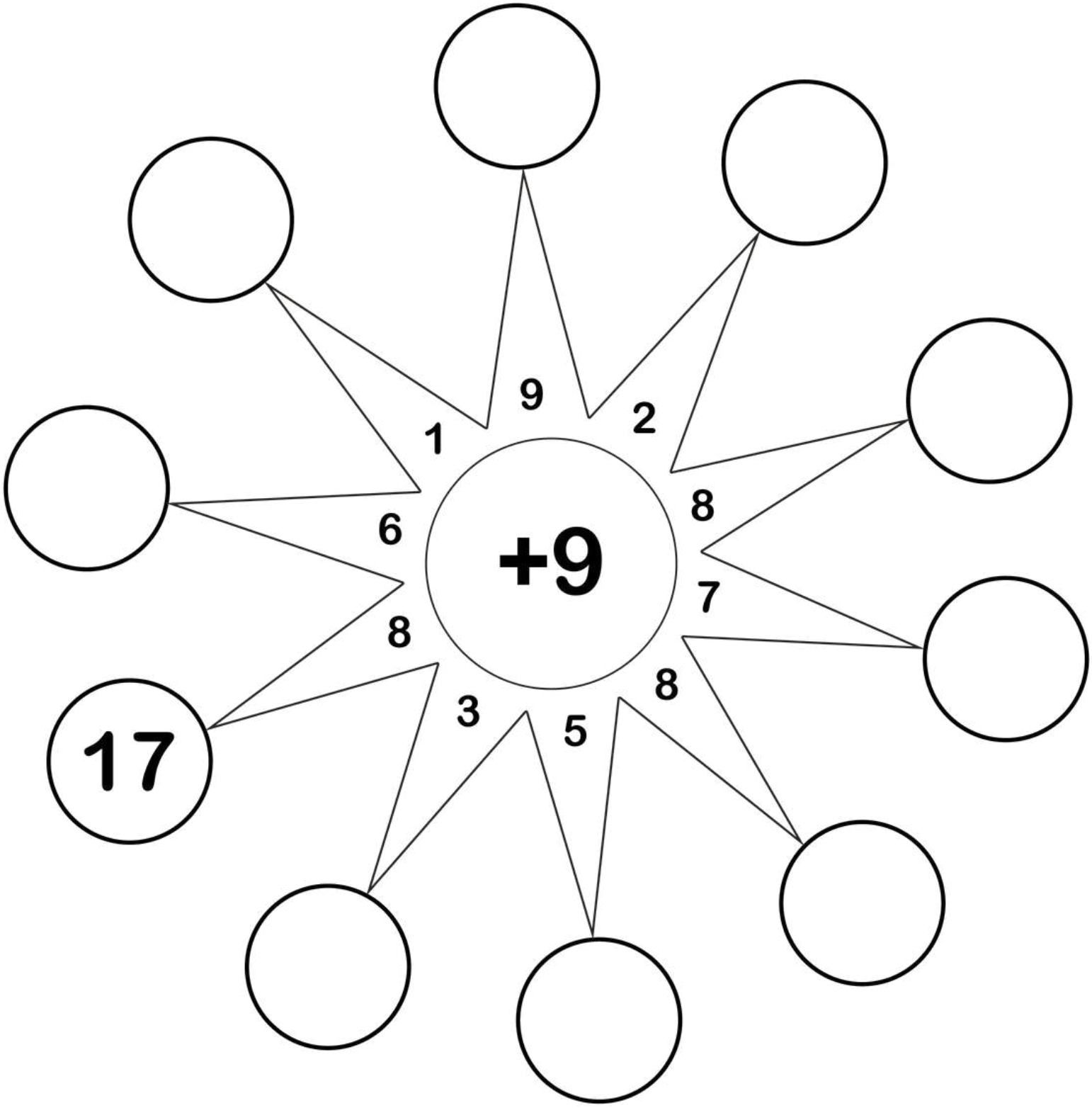

Uzupełnij działania.

Kapitan Nauka

Uzupełnij działania i pokoloruj obrazki.

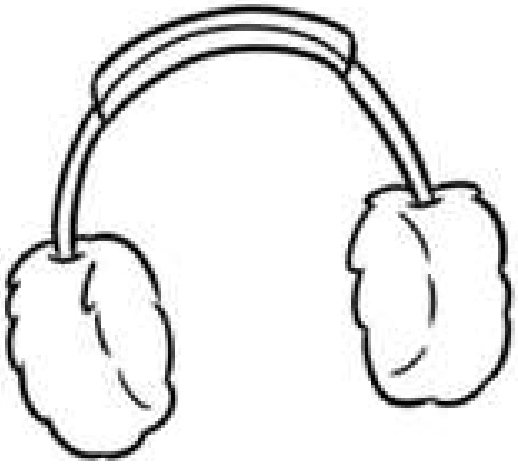

8 - 7	4 + 6	6 - 2

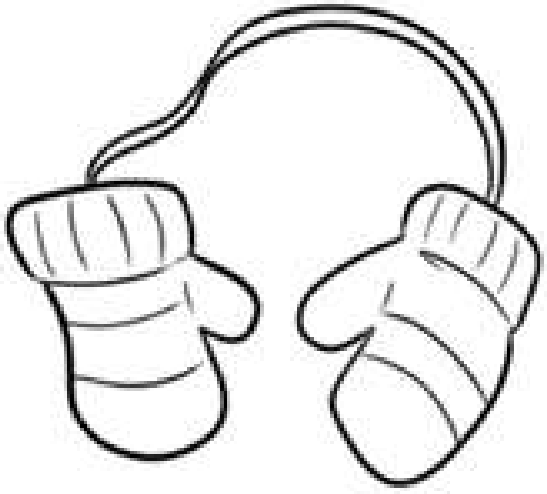

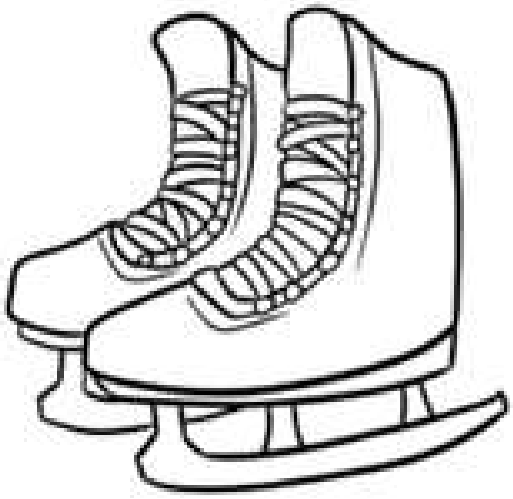

1 + 5	4 - 2	5 + 4
2 + 5	3 + 5	7 + 2

9 - 8	4 - 1	9 - 5

Kapitan Nauka

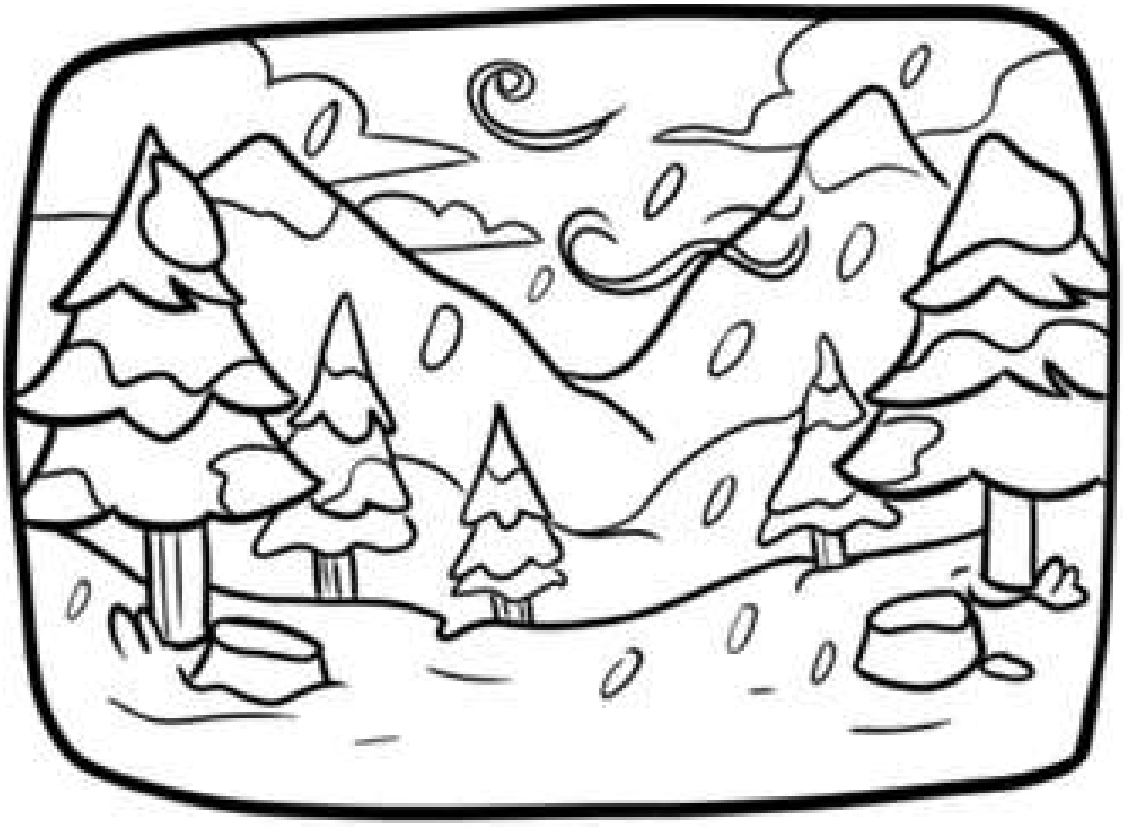

Uzupełnij działania i pokoloruj obrazek!

6 - 4

5 - 3

4 - 2	4 - 3	6 - 5	5 - 2	6 - 2

5 - 4	6 - 3	4 - 1	6 - 1	5 - 1

Kapitan Nauka

Rozwiąż działania.

1.

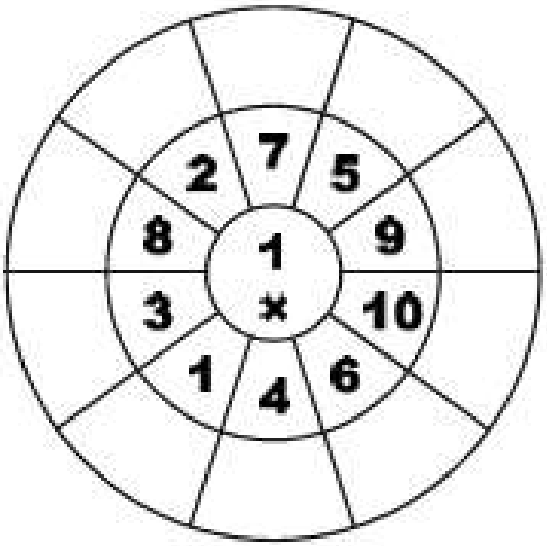

2.

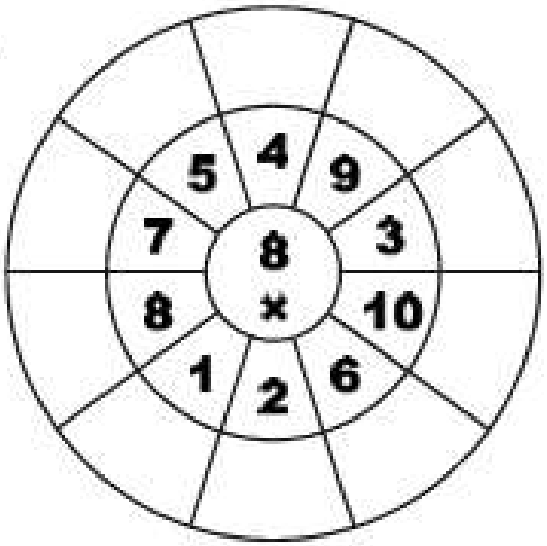

3.

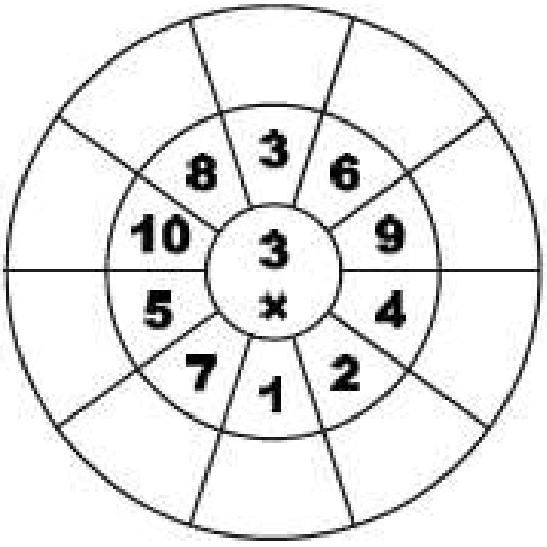

4.

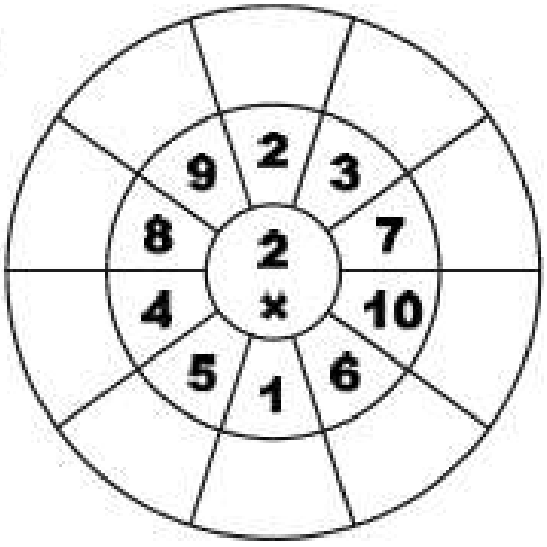

5.

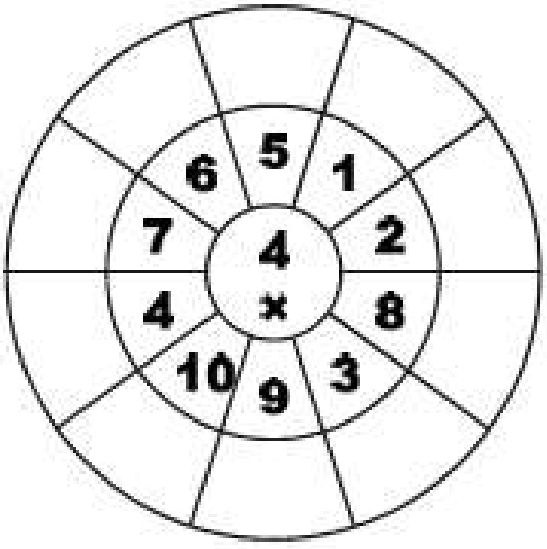

6.

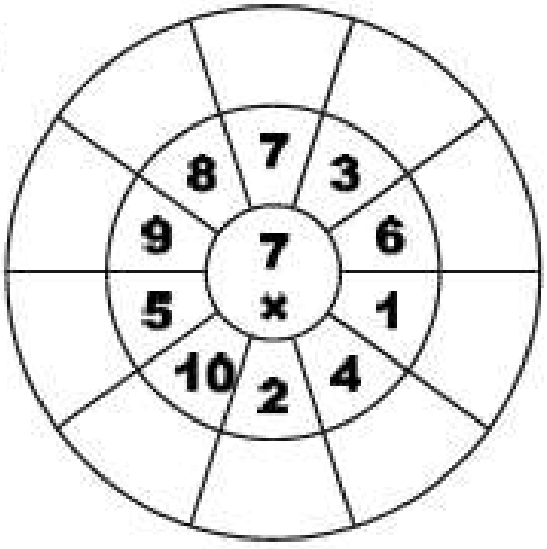

Kapitan Nauka

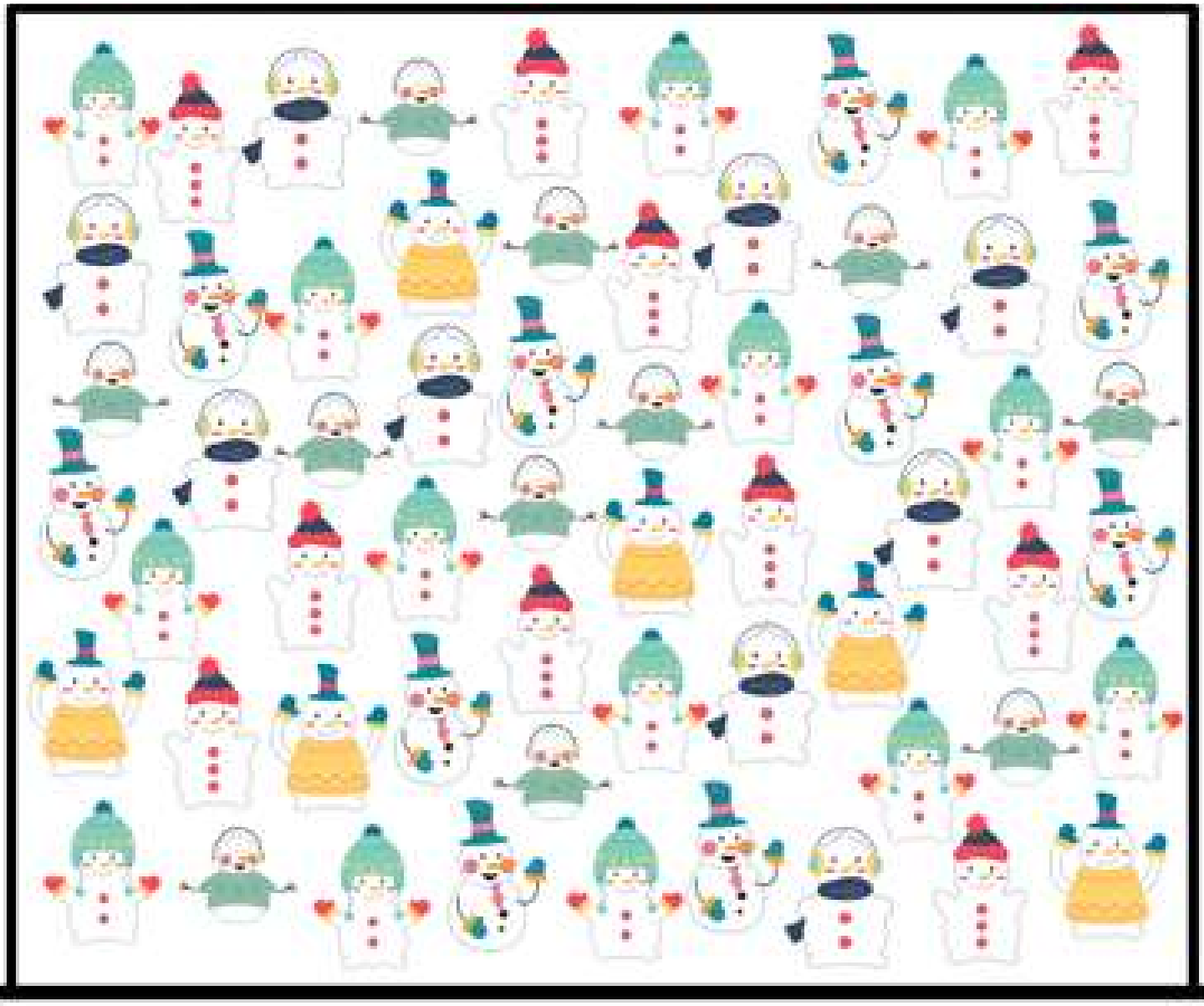

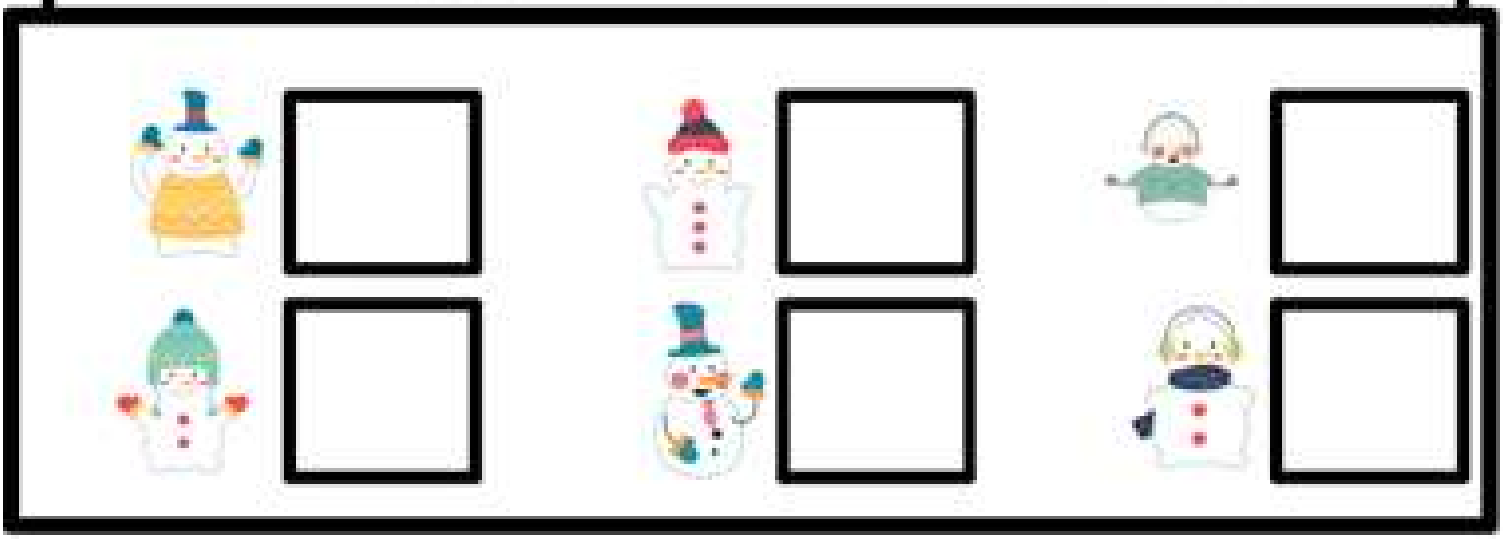

Zlicz poszczególne obiekty.

Kapitan Nauka

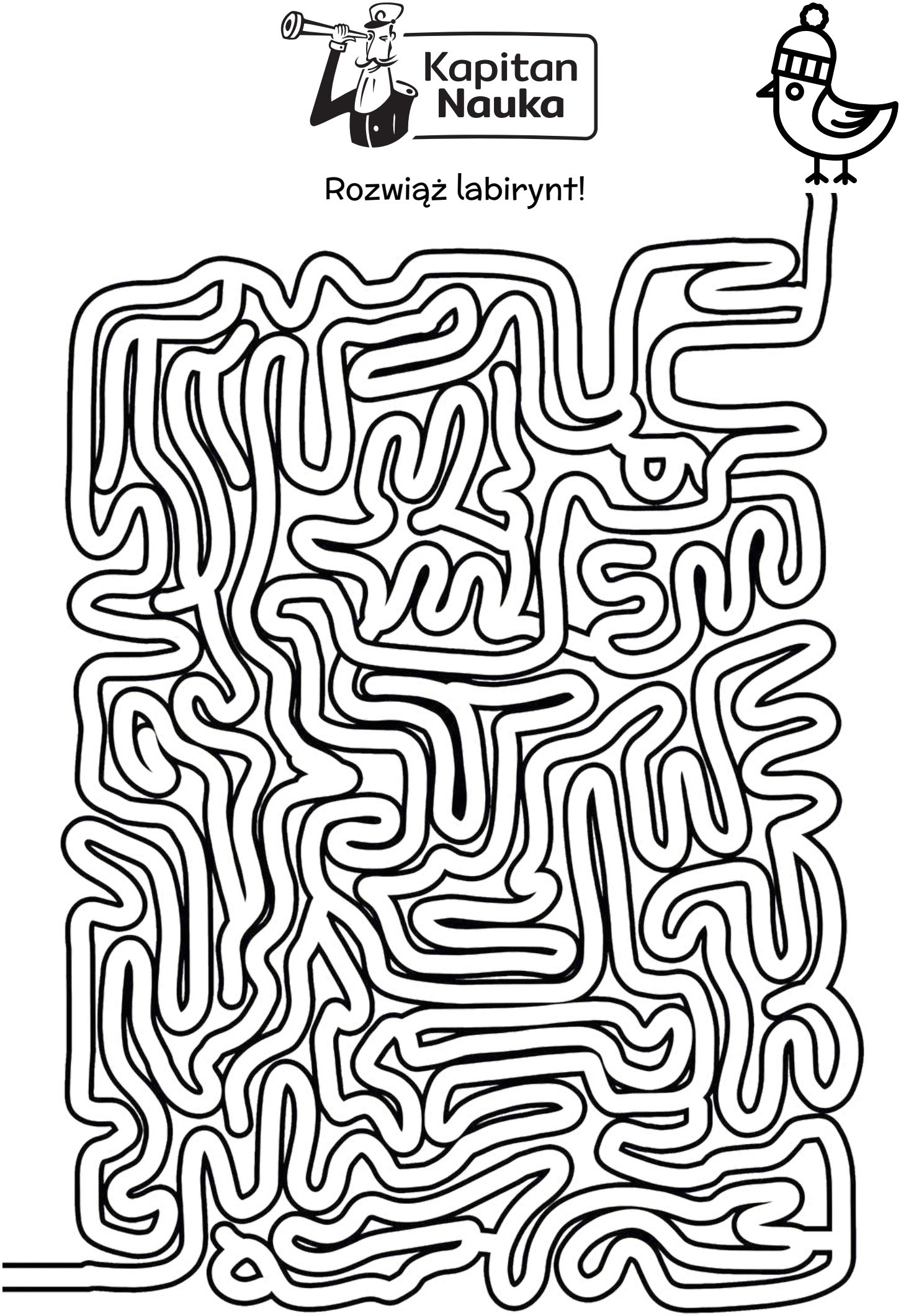

Rozwiąż labirynt!

Kapitan Nauka

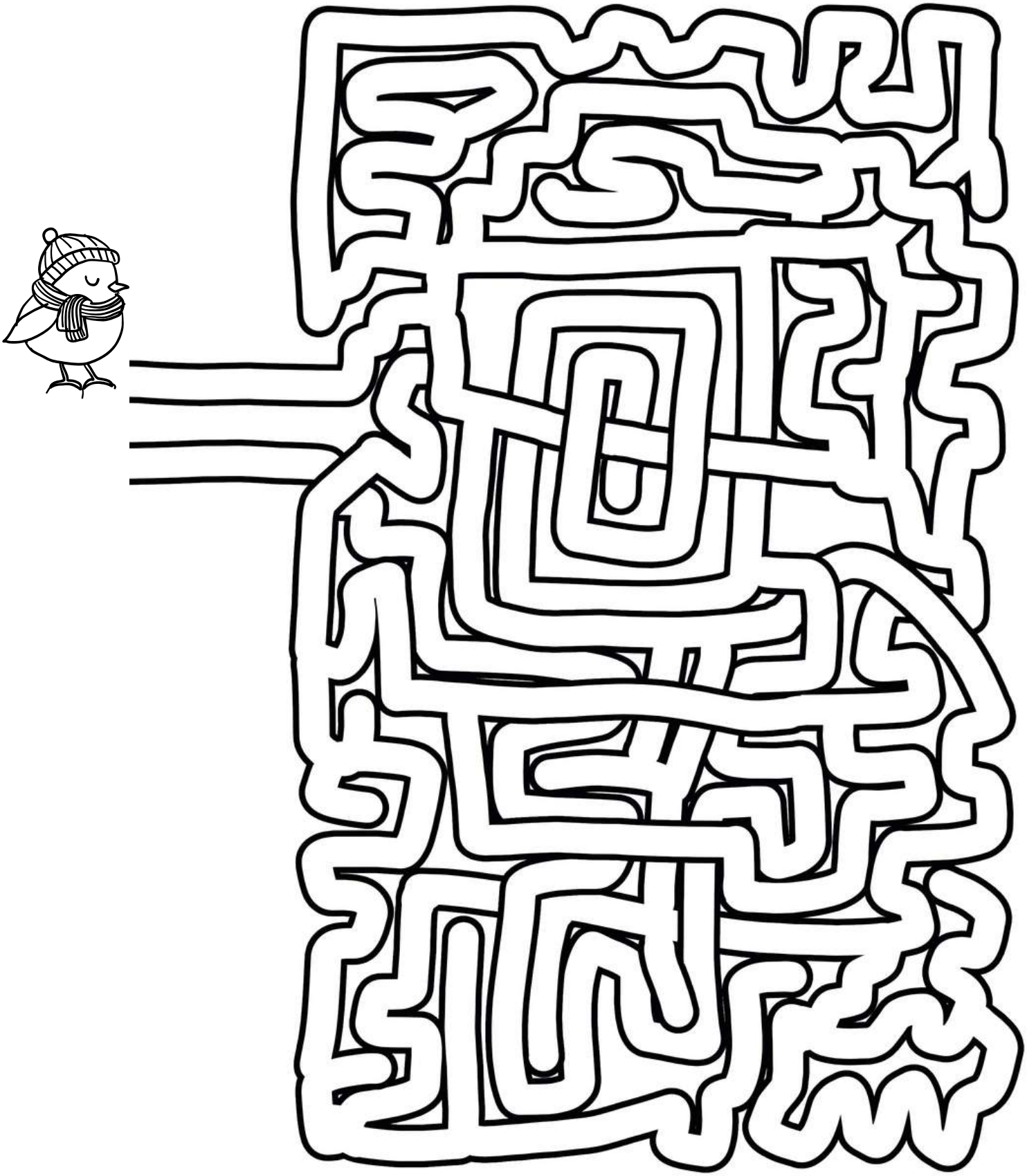

Rozwiąż labirynt!